Hanging Out the Washing

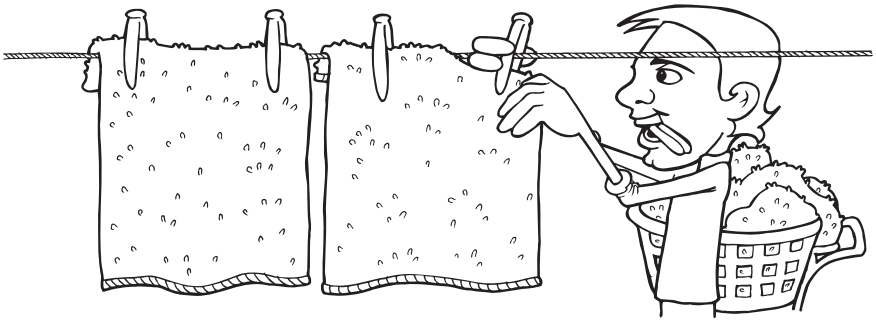

Mr Smith is hanging out his towels to dry.

He uses 2 pegs for each towel.

1 How many pegs does he use if he hangs out 5 towels?

Answer: _____

Draw the towels and pegs.

Adapted:
Solve Non-Routine Real World Mathematics Problems Workbook 1
© Singapore Asia Publishers Pte Ltd. All rights reserved.
Reproducible for home/classroom use only.
STRICTLY NOT FOR SALE.
Look for other useful resources: www.sapgrp.com

2

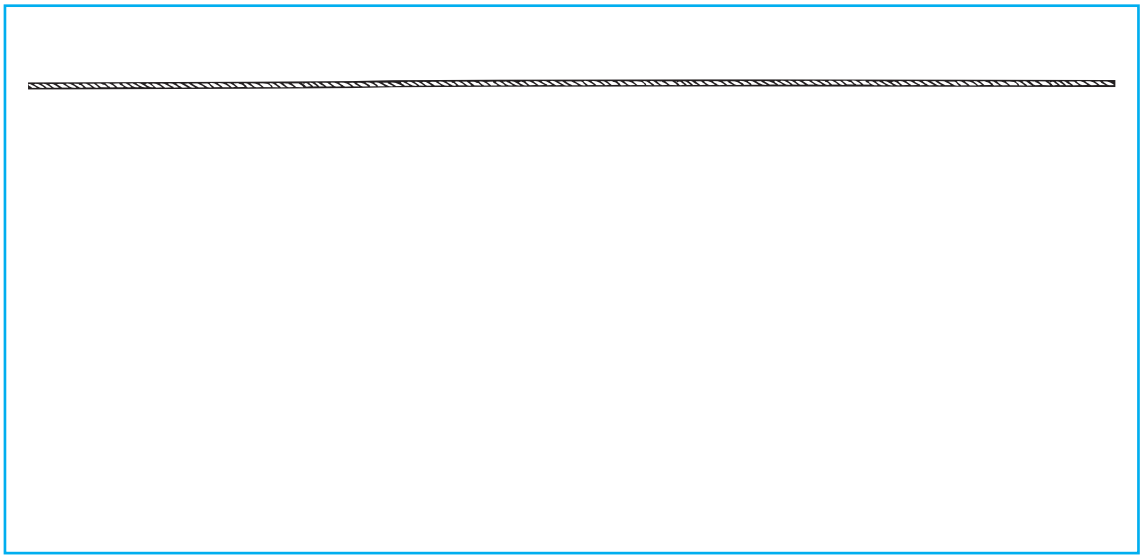

What about for 9 towels?

Answer: _____

Draw the towels and pegs.

Answers:

1 10 pegs

2 18 pegs

Adapted:
Solve Non-Routine Real World Mathematics Problems Workbook 1
© Singapore Asia Publishers Pte Ltd. All rights reserved.
Reproducible for home/classroom use only.
STRICTLY NOT FOR SALE.
Look for other useful resources: www.sapgrp.com