Interpreting data and completing picture graphs

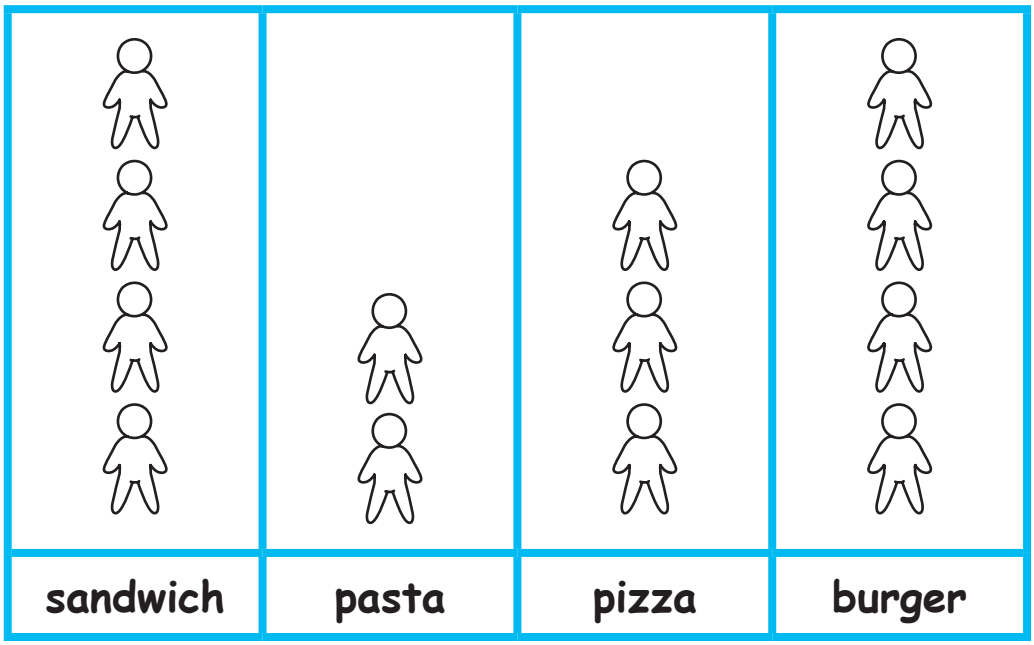

Look at the picture graph and fill in the correct numbers.

Favourite Food

(Each stands for 1 child.)

1. _____ children like pasta.

2. The same number of children like _____ and _____.

3. More children like pizza than _____.

Conquer Pre-school Mathematics K2B
© Singapore Asia Publishers Pte Ltd. All rights reserved.
Reproducible for home/classroom use only.
STRICTLY NOT FOR SALE.

Telling Time

Write the time using "o'clock" or "half-past".

1

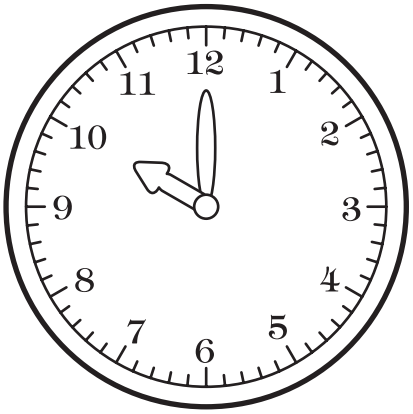

2

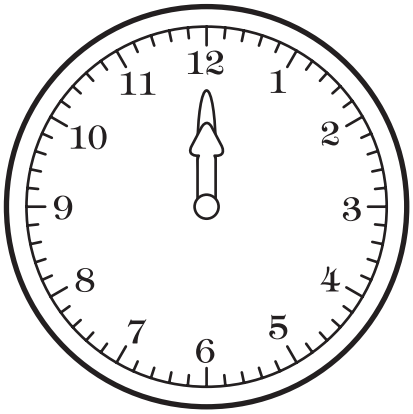

3

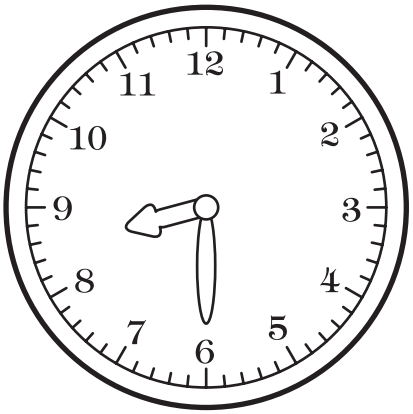

4

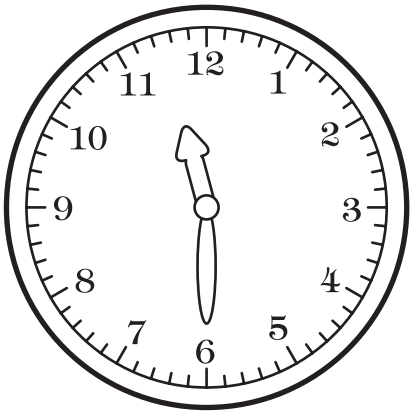

Conquer Pre-school Mathematics K2B
© Singapore Asia Publishers Pte Ltd. All rights reserved.
Reproducible for home/classroom use only.
STRICTLY NOT FOR SALE.