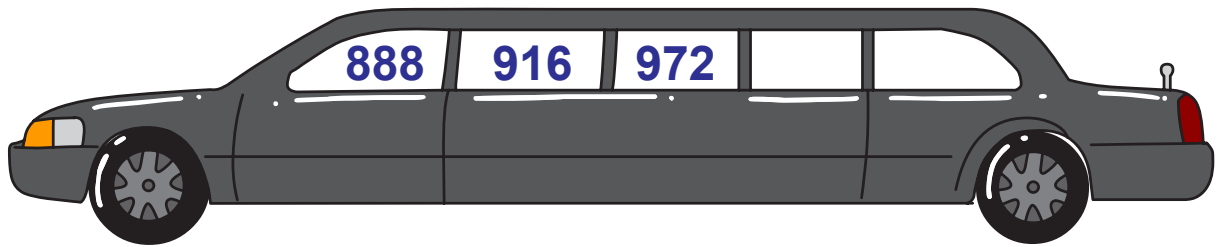




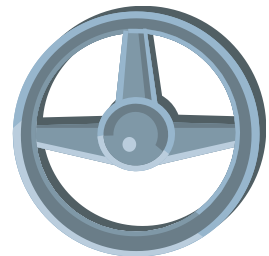
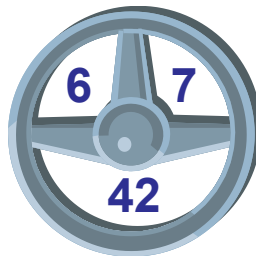


WHOLE NUMBERS

1. Complete the number pattern.







2. Study the number patterns below. Fill in the blanks.

(a)



(b)

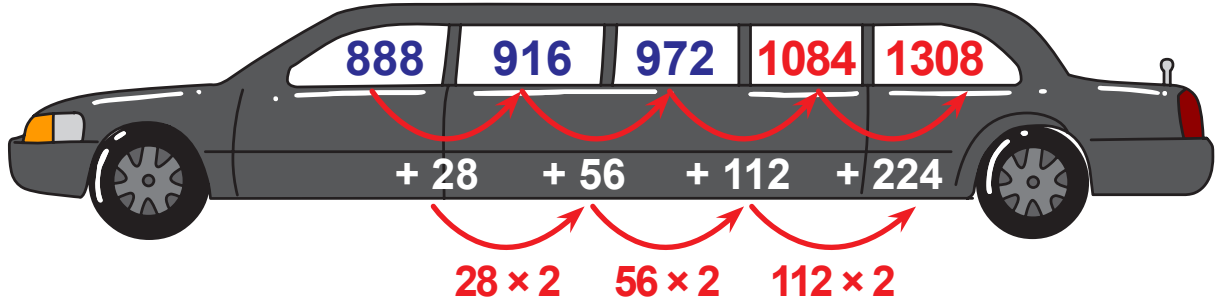





ANSWER TO

WHOLE NUMBERS

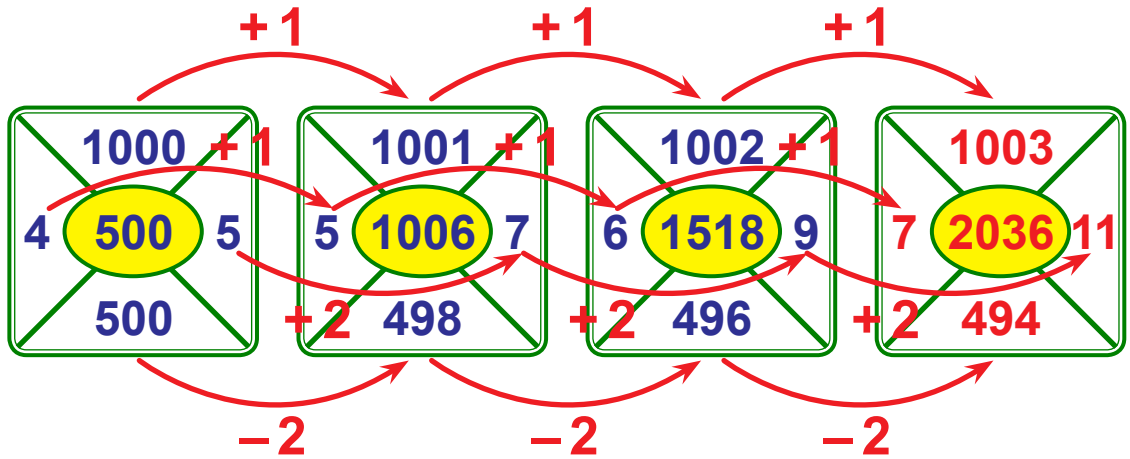
1.



2. (a)



(b)



$$1000 - 500 = 500$$

$$1001 - 498 = 503$$

$$1002 - 496 = 506$$

$$1003 - 494 = 509$$

$$5 - 4 = 1$$

$$7 - 5 = 2$$

$$9 - 6 = 3$$

$$11 - 7 = 4$$

$$500 \times 1 = 500$$

$$503 \times 2 = 1006$$

$$506 \times 3 = 1518$$

$$509 \times 4 = 2036$$